Name, date, and period required to receive credit!

Name _____ Date _____ Period _____

Solve Linear Systems by Graphing

1.

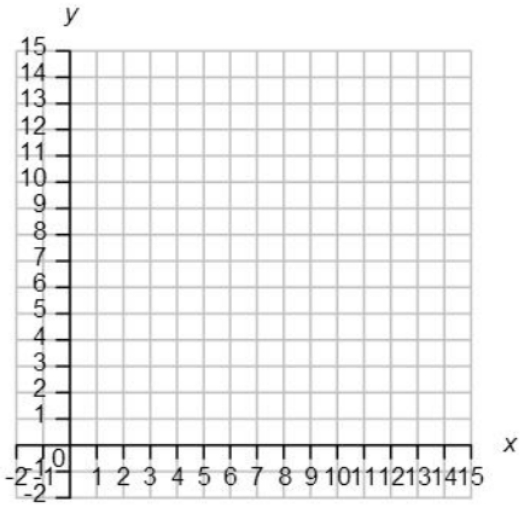

Find the value of two numbers if their sum is 12 and their difference is 2.

Answer:

2.

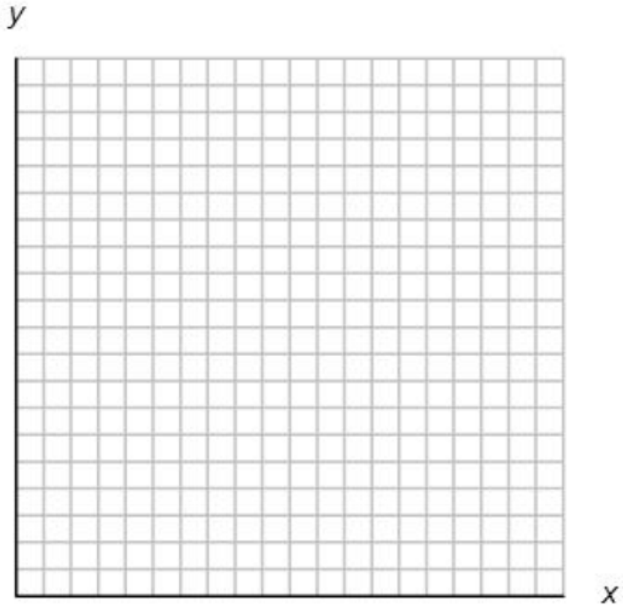

When do they cost the same? Gym Muscles charges a $40 signup fee and then $20 per month while Gym Slim does not charge a signup fee but charges $30 per month.

Equations:

Gym Muscles:

Gym Slim:

Answer: