Name, date, and period required to receive credit!

Name _____ Date _____ Period _____

Solve Linear Systems by Graphing

3.

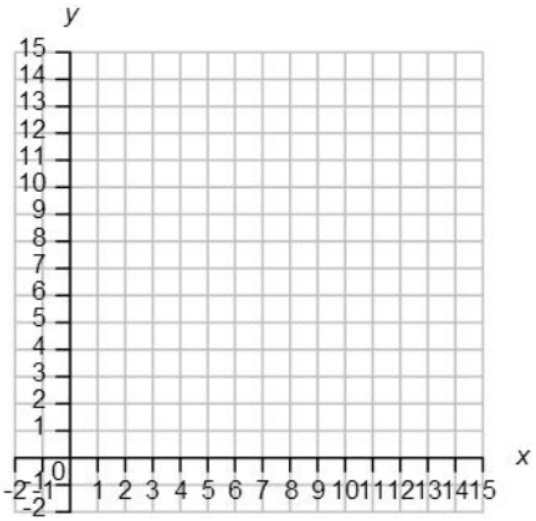

Find the value of two numbers if their sum is 10 and their difference is 6.

Answer:

4.

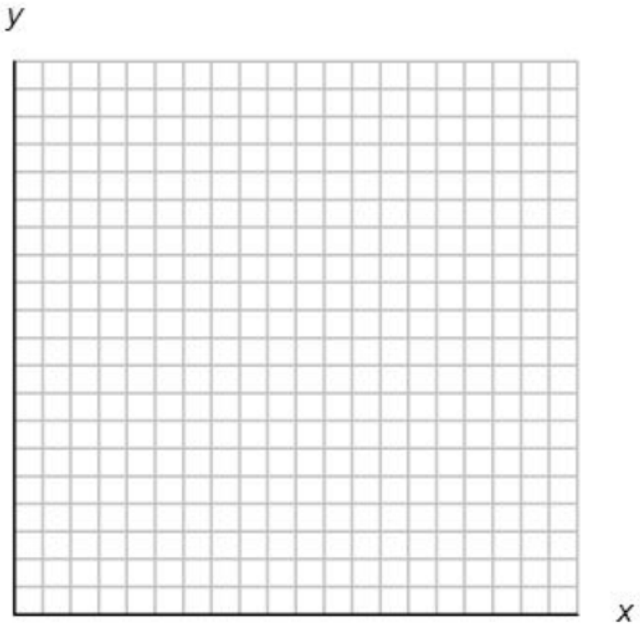

When do they cost the same? Gym Muscles charges a $50 signup fee and then $10 per month while Gym Slim does not charge a signup fee but charges $15 per month.

Equations:

Gym Muscles:

Gym Slim:

Answer: