Name _____ Date _____ Class _____

SKILL 18

Skills Readiness

Graph Numbers on a Number Line

To graph numbers on a number line:

- Step 1: Examine the number line and determine how it is divided.
- Step 2: Take note of whether the number is positive (located to the right of 0) or negative (located to the left of 0).
- Step 3: Move the appropriate number of spaces from 0 (or another integer) and place a point on the number line.

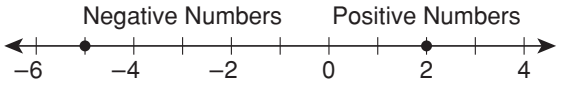

Example: Graph −5 and +2 on the number line:

Example: Graph −0.5 and +1.5 on the number line:

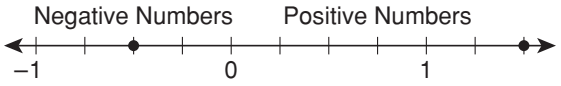

Practice on Your Own

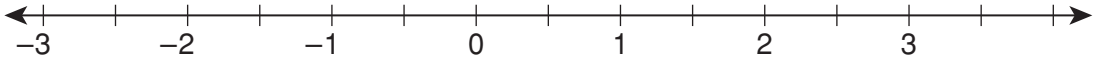

Graph each number on the same number line.

Graph each number on the same number line.

1. 4 **2.** −3 **3.** 2.5 **4.** −1.5 **5.** 0.8

6. 3 **7.** −5.5 **8.** 7 **9.** −6 **10.** 5

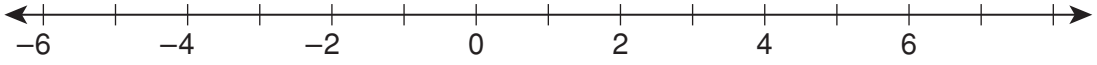

Check

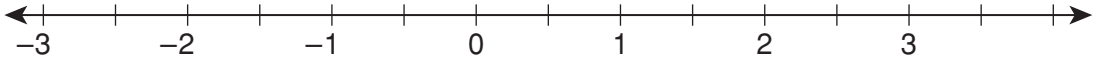

Graph each number on the same number line.

11. −1 **12.** 1 **13.** 3.5 **14.** −2.5 **15.** 2

16.

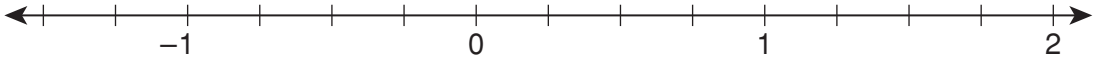

0.2 **17.** −0.5 **18.** −0.6 **19.** −1.5 **20.** 1.4

Copyright © by Holt McDougal.
All rights reserved.